Öğrencinin:
Adı Soyadı: ..... Sınıfı: .....

Kesirler (Bütün/Yarım - 2)

1.

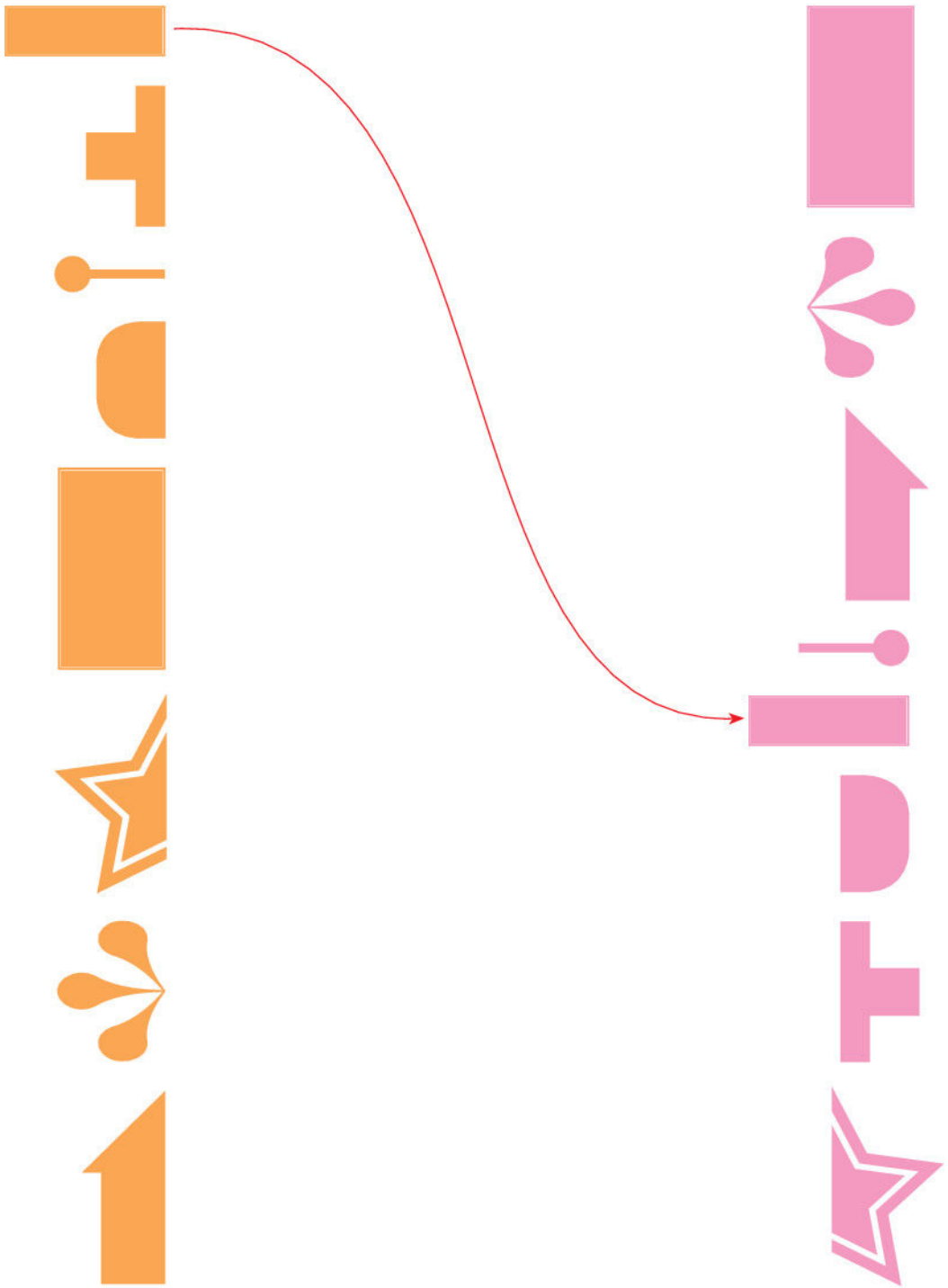

Aşağıda yarım olarak verilmiş şekilleri bütüne tamamlayan şekil ile eşleştirelim.

HAKİM YAYINCILIK

2.

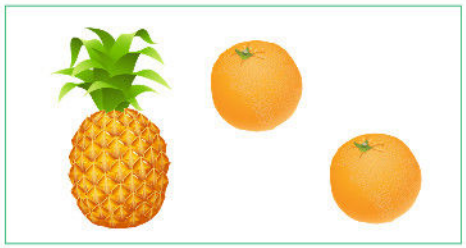

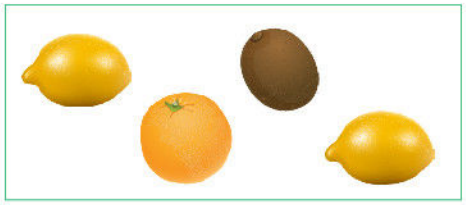

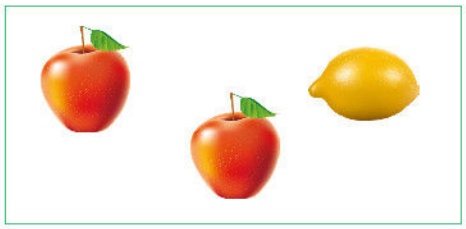

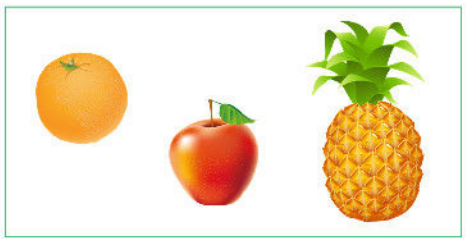

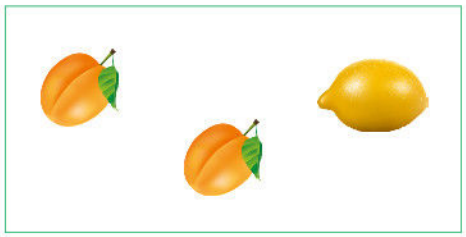

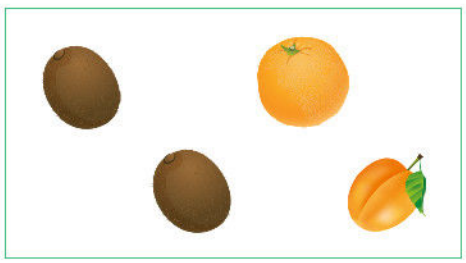

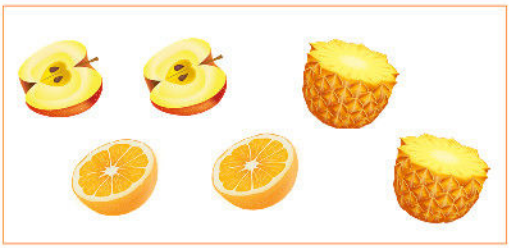

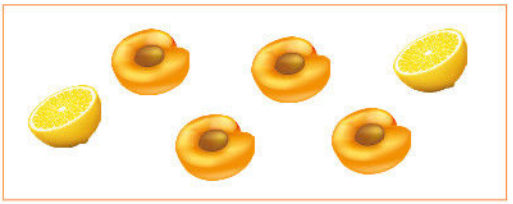

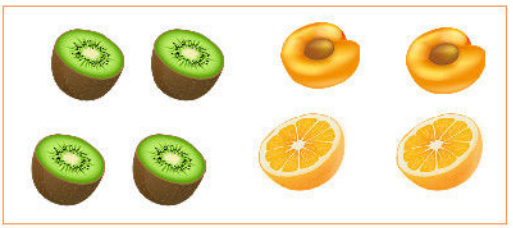

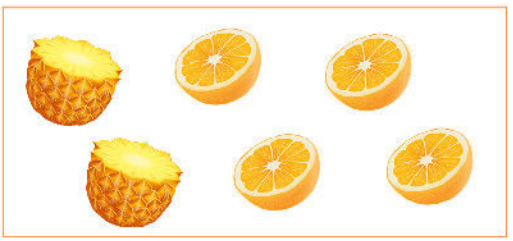

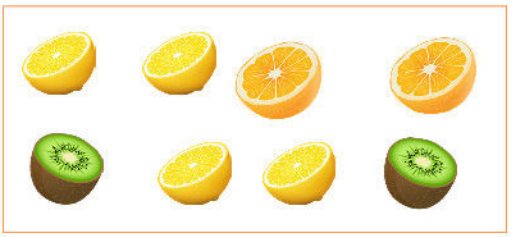

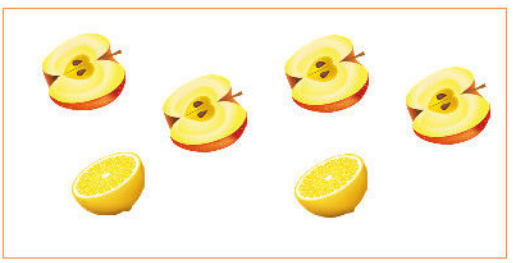

Aşağıda bütün olarak verilmiş meyveleri yarımlarının olduğu kutularla eşleştirelim.

Öğrencinin:
Adı Soyadı: ..... Sınıfı: .....

Cisimleri Özelliklerine Göre Sınıflandıralım

1.

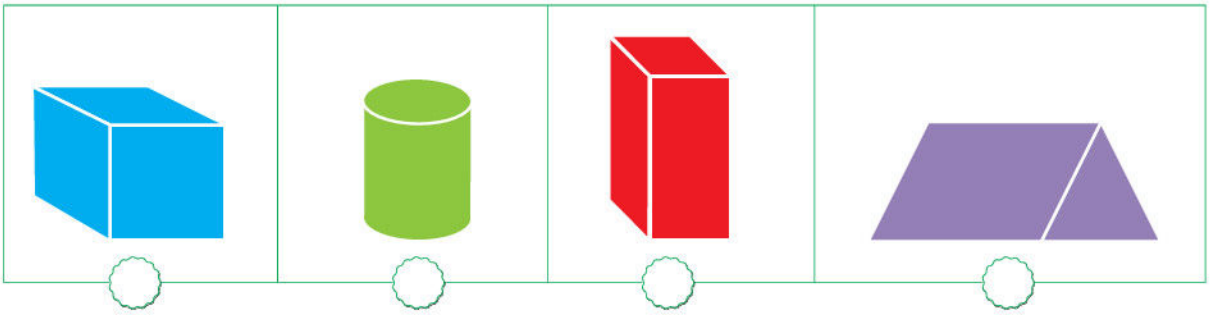

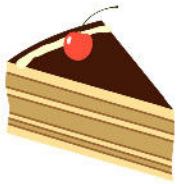

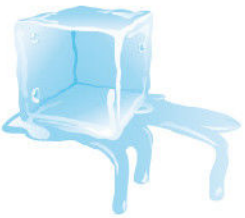

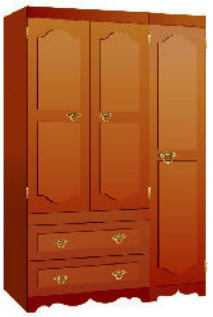

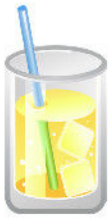

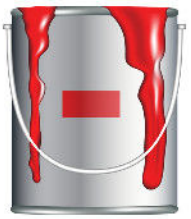

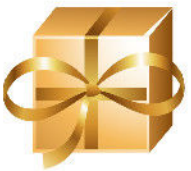

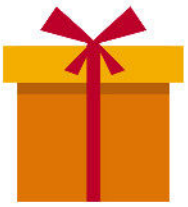

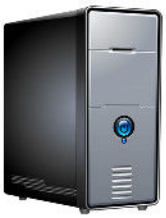

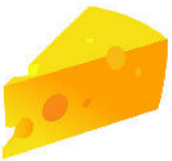

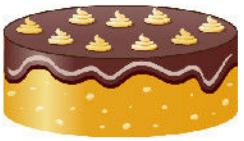

Aşağıdaki geometrik cisimleri benzedikleri nesnelerle eşleştirelim.

2.

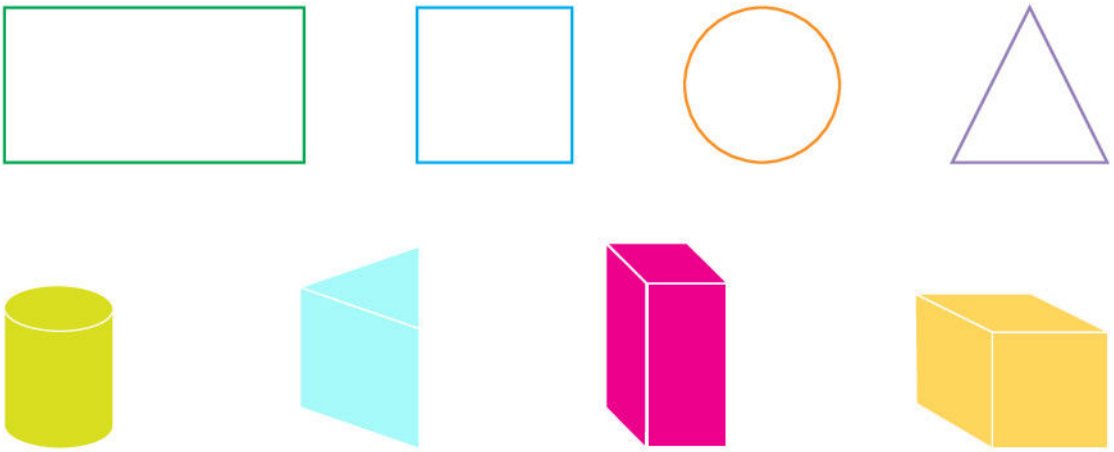

Aşağıdaki şekiller hangi cisimlerin düz yüzü olabilir? Eşleştirelim.

3.

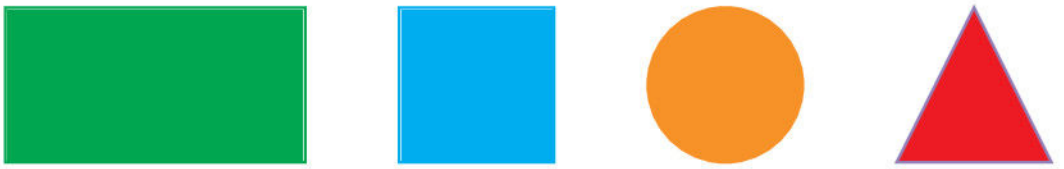

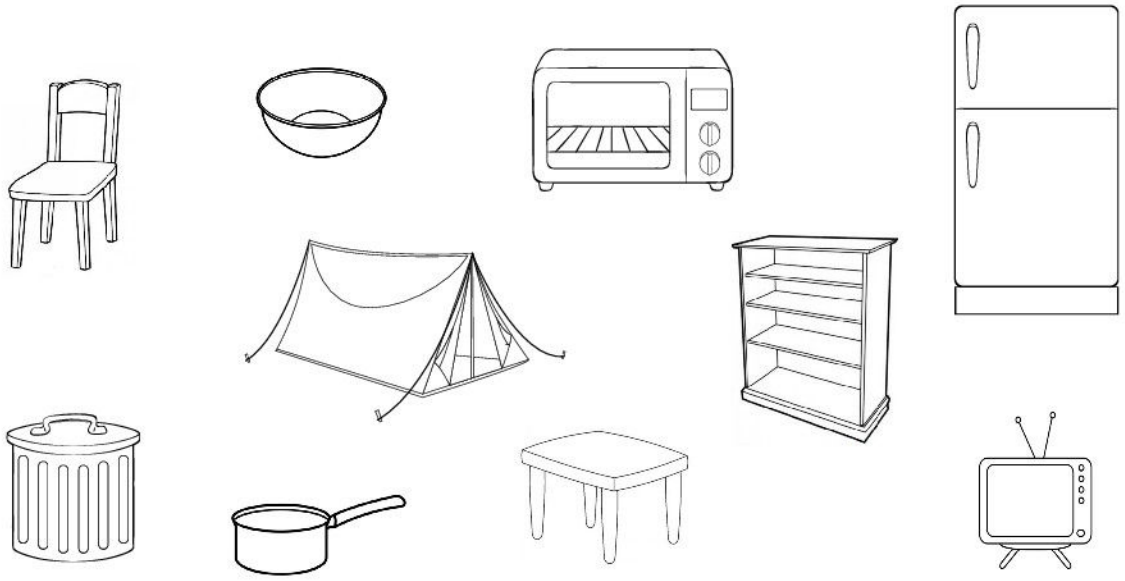

Düz yüzleri aşağıdaki şekillere benzeyen nesneleri, şekillerle aynı renge boyayalım.

HAKİM YAYINCILIK

Öğrencinin:
Adı Soyadı: ..... Sınıfı: .....

Kesirler (Bütün/Yarım - 1)

1.

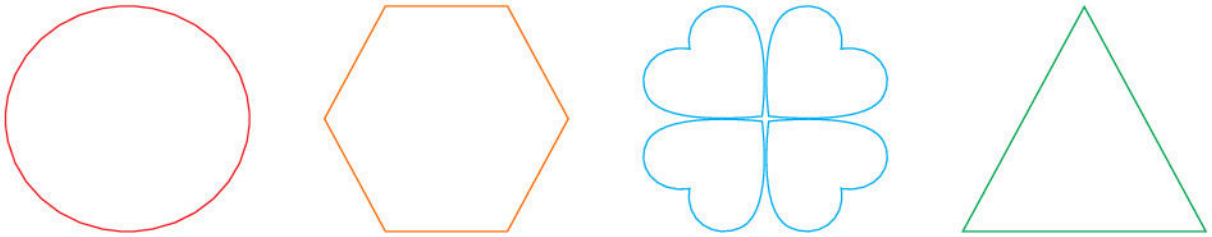

Aşağıdaki şekilleri iki eş parçaya ayıralım. Her bir parçayı farklı renge boyayalım.

2.

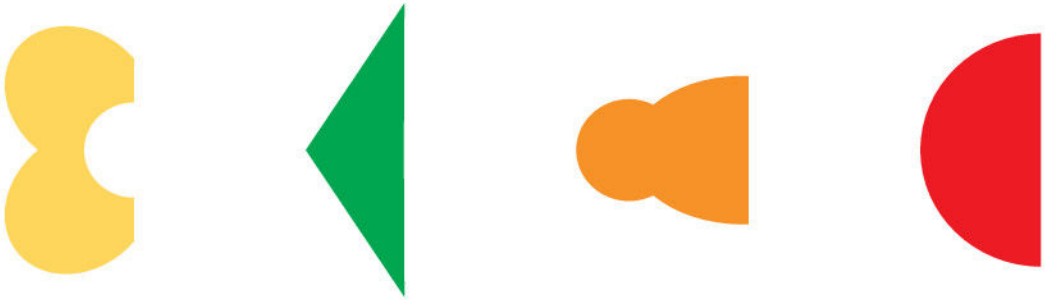

Aşağıda yarım olarak verilmiş şekilleri tamamlayalım.

3.

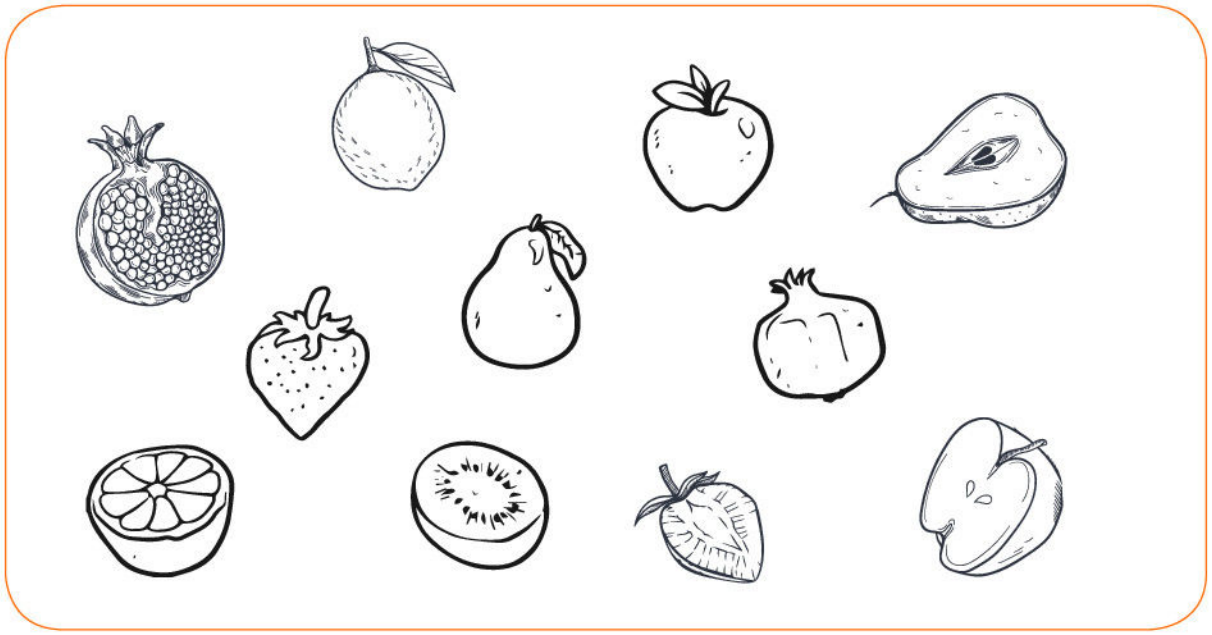

Aşağıda yarım olarak verilen meyveleri kırmızıya, bütün meyveleri maviye boyayalım.

4. Aşağıda bütün olarak verilen ekmekleri iki eş parçaya bölerek yarımlarını çizelim. Noktalı yerleri uygun ifadelerle dolduralım.

1 bütün ekmek	=	2 yarım ekmek eder.
.....	=	.....
.....	=	.....
.....	=	.....

5. Aşağıda yarım olarak verilen ekmekleri birleştirerek bütünlerini çizelim. Noktalı yerleri uygun ifadelerle dolduralım.

6 yarım ekmek	=	3 bütün ekmek eder.
.....	=	.....
.....	=	.....
.....	=	.....

HAKİM YAYINCILIK